JNVST Class 6 Syllabus

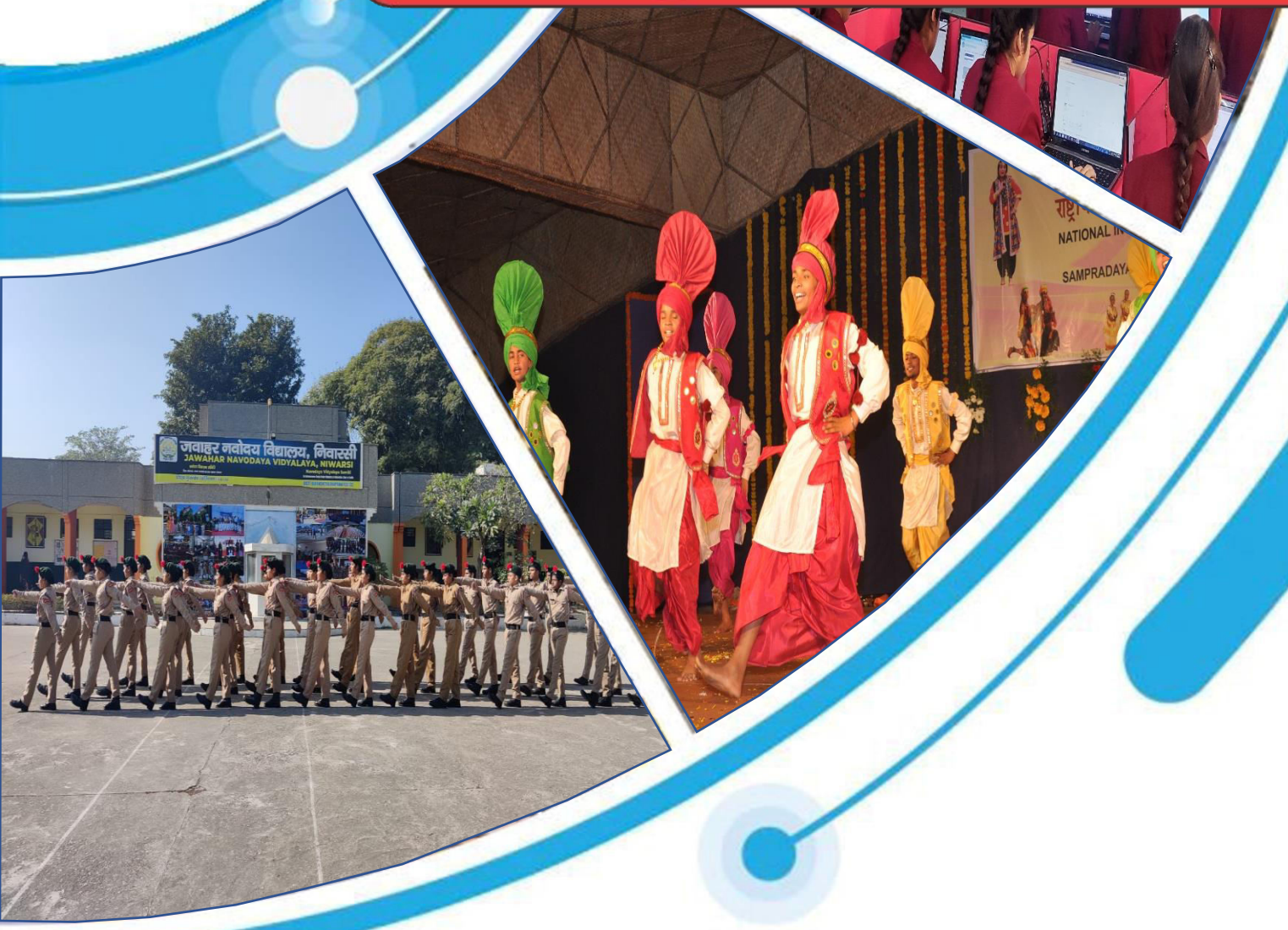

Jawahar Navodaya Vidyalaya Selection Test (JNVST) - Class 6

Prospectus

Syllabus PDF

Navodaya Vidyalaya Samiti

An autonomous Body Under Ministry of Education

(Department of School Education and Literacy)

Govt. Of India

5. Composition of the Test

The selection test will be of two-hour duration from 11:30 am to 01:30 pm and will have 3 sections with only objective type questions. There are 80 questions in all for 100 marks.

Type of Test	Number of Questions	Marks	Duration
Mental ability Test	40	50	60 Minutes
Arithmetic Test	20	25	30 Minutes
Language Test	20	25	30 Minutes
Total	**80**	**100**	**2 Hours**

A single test booklet comprising of all the three sections will be given to each candidate. Additional time of 40 minutes will be allowed for "Divyang students" (differently-abled students)

6. Method of Recording Answers

a) A separate OMR (Optical Mark Recognition) answer sheet will be provided. Candidates are required to indicate their answers at an appropriate place on the OMR sheet. A copy of specimen OMR Sheet will be uploaded in the website of NVS.

b) **Only Blue/Black Ball Point Pen is to be used to write on the OMR Sheet.** Candidates should bring their own ball point pens. **Use of pencil is strictly prohibited.**

c) For each question, there are four probable answers, out of which only one is correct. **The candidate is required to select the correct answer and darken the corresponding circle** of the chosen answer. For example, if your answer for Question no. 37 is C, darken the circle under C as given below.

37. A B **C** D

d) No change in the darkened circle is allowed. Striking, applying white/correction fluid and erasing on the OMR sheet is also not allowed. Such answers will not be evaluated.

e) 1.25 marks will be given for every correct answer.

f) No negative marking will be done.

Download Navodaya Vidyalaya Exam JNVST Class 6 Free Practice PDF

WhatsApp

Join Whatsapp Group - Click here

Join Telegram Channel - Click here

Navodaya Quiz / PDF Class - 6

Download Navodaya Quiz PDF APP (10000+ Ques.) - Click here

Nature of the test

Section-1Mental Ability Test (MAT)

This is a non – verbal test. Questions are based on figures and diagrams only. Questions are meant to assess general mental functioning of the candidates. The section is divided into ten parts having 4 questions each. Given below are some examples:

PART-I (ODD-MAN OUT)

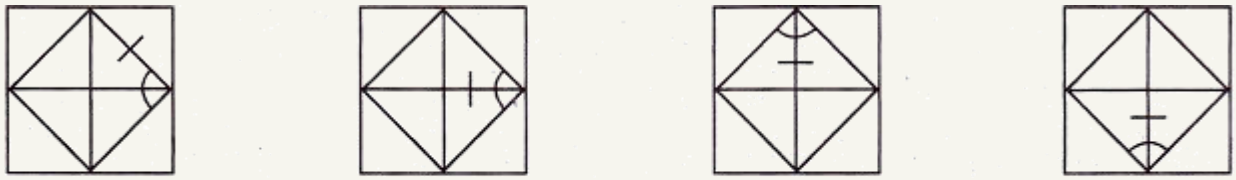

Directions: In questions 1 to 4, four figures A,B,C and D have been given in each question. Of these four figures, three figures are similar in some way and one figure is different. Select the figure which is different.

(A) (B) (C) (D)

Correct answer is (A)

PART- II (FIGURE MATCHING)

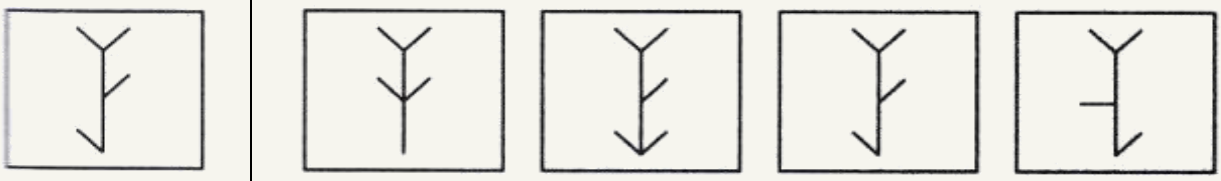

Directions:

In questions 5 to 8, a problem figure is given on the left side and four answer figures marked A, B, C and D are given on the right side. Select the answer figure which is exactly the same as the problem figure.

(A) (B) (C) (D)

Correct answer is (C)

PART

Part- III (PATTERN COMPLETION

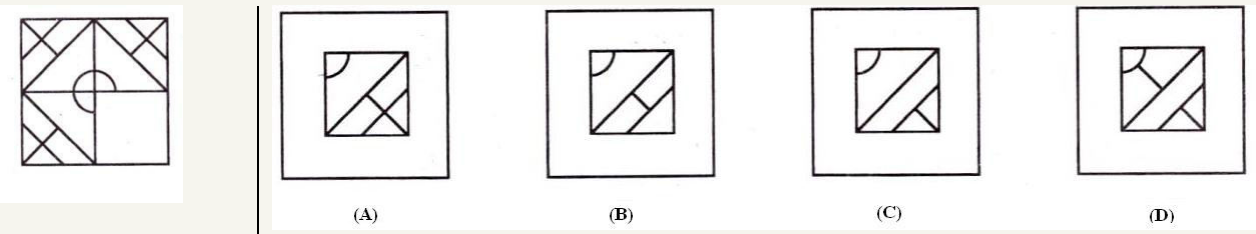

Directions:

In questions 9 to 12 there is a problem figure on the left-hand side, a part of which is missing. Observe the answer figures A, B, C and D on the right-hand side and find out the answer figure which without changing the direction, fits in the missing part of the problem figure in order to complete the pattern in the problem figure.

Correct answer is (A)

PART- IV (FIGURE SERIES COMPLETION)

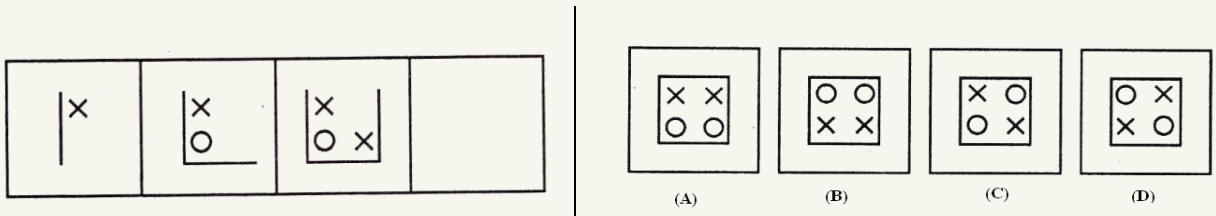

Directions:

In questions 13 to 16, there are three problem figures on the left-hand side and the space for the fourth figure is left blank. The problem figures are in a series. Find out one figure among the answer figures given on the right-hand side, which occupies the blank space for the fourth figure on the left-hand side and completes the series.

Correct answer is (C)

PART-V (ANALOGY)

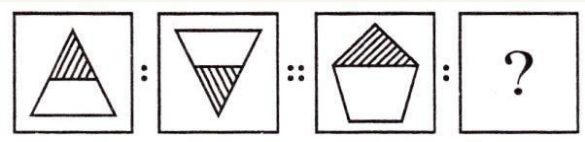

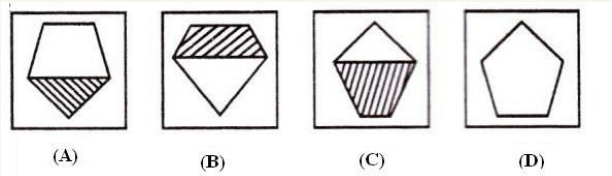

Directions:

In questions 17 to 20, there are two sets of two problem figures each. The second set has a mark of interrogation (?). There exists a relationship between the first two problem figures. Similar relationship should exist between the third and fourth problem figure. Select one of the answer figures which replaces the mark of interrogation.

Correct answer is (A)

PART - VI [Geometrical Figure Completion (Triangle, Square, Circle)]

Directions:

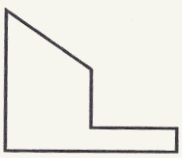

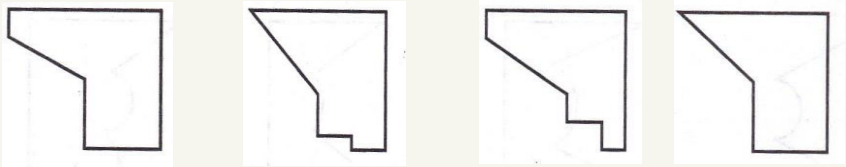

In questions 21 to 24 one part of a geometrical figure is on the left-hand side as question figure and the other one is among the four answer figures A, B, C and D given on the right-hand side. Find out the figure that completes the geometrical figure.

(A) (B) (C) (D)

Correct answer is (A)

PART – VII (MIRROR IMAGING)

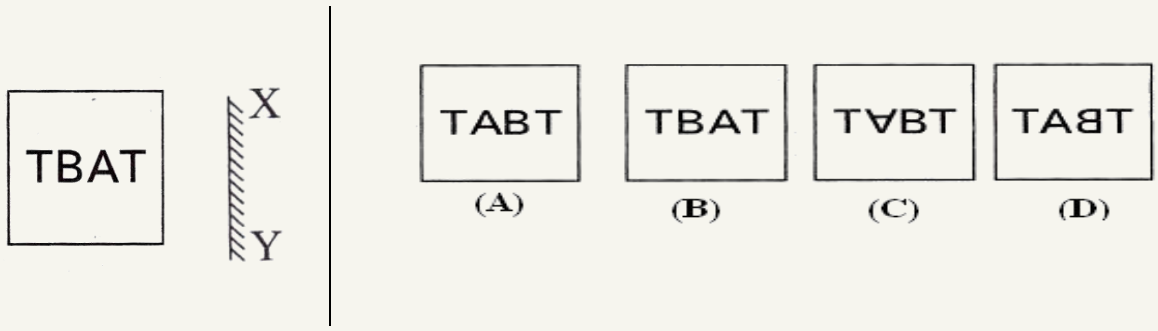

Directions:

In questions 25 to 28 there is a problem figure on the left side and four answer figures marked A, B, C and D are given on the right side. Select the answer figure which is exactly the mirror image of the problem figure when the mirror is held at X Y.

Correct answer is (D)

PART - VIII (PUNCHED HOLD PATTERN - Folding/Unfolding)

Directions:

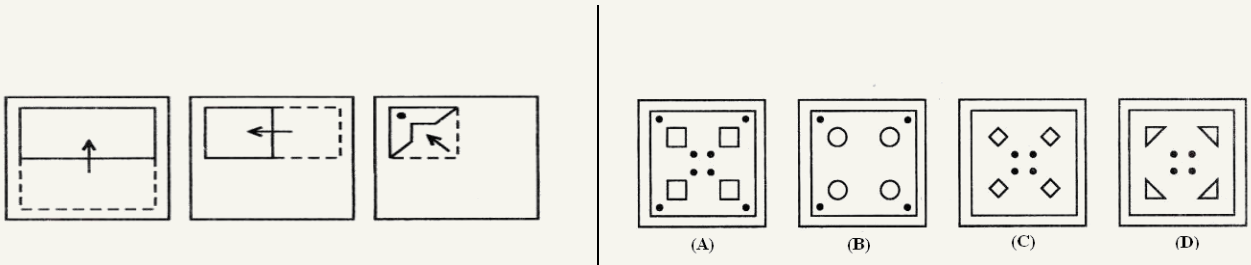

In question 29 to 32 a piece of paper is folded and punched as shown in problem figures on the left side and four answer figures marked A, B, C and D are given on right side. Select the answer figure which indicates how the paper will appear when opened (unfolded).

Correct answer is (A)

PART - IX (SPACE VISUALISATION)

Directions:

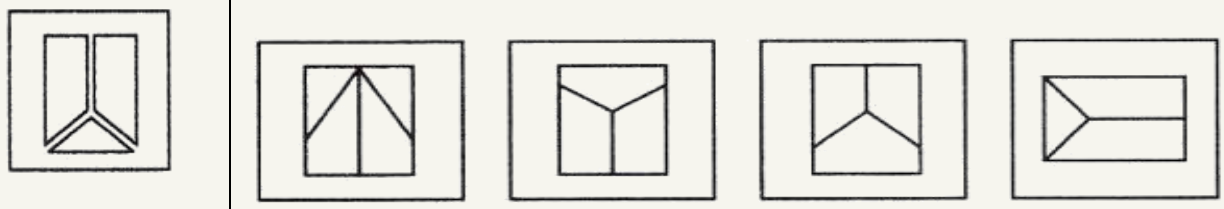

In questions 33 to 36 a problem figure is given on the left side and four answer figures, marked A, B, C and D are given on the right side. Select the answer figure which can be formed from the cut-off pieces given in the problem figure.

(A) (B) (C) (D)

Correct answer is (D)

PART –X (EMBEDDED FIGURE)

Directions:

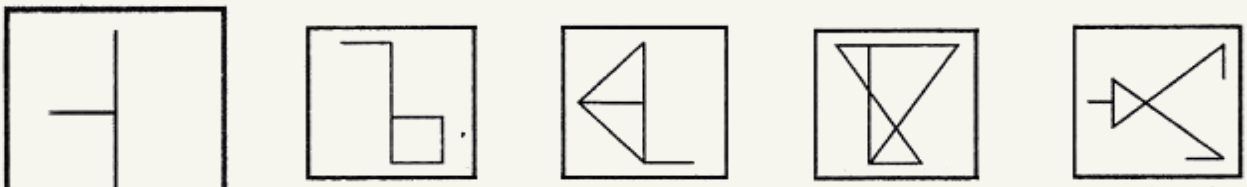

In questions 37 to 40 a problem figure is given on the left side and four answer figures, marked A, B, C and D are given on the right side. Select the answer figure in which the problem figure is hidden/ embedded.

(A) (B) (C) (D)

Correct answer is (B)

नवोदय प्रवेश परीक्षा कक्षा 6 के लिए
eParikshа लेकर आया है सबसे बेहतरीन पुस्तक
(JNVST Class 6 Guide Book)

◆ इस पुस्तक में -
- Previous Year Papers
- Numerical Ability (अंकगणित परीक्षण)
- Mental Ability (मानसिक योग्यता परीक्षण)
- Language Ability (भाषा परीक्षण)
- 5 Model Papers + OMR Sheets

Helpline
8696503800

Important -
इस पुस्तक को Coaching/School अपनी Brand Name में Publish करवा सकते है.

Navodaya Selection Combo Pack

JNVST Class 6

eParikshа India Publication

नवोदय परीक्षा कक्षा 6 में निश्चित सफलता के लिए जरूर पढ़ें...

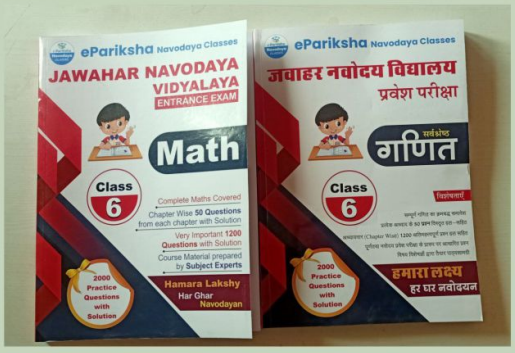

JNVST Class 6
Maths Practice Book
2000 Important Questions
Call @ 8696503800

परीक्षा से पहले 10 परीक्षा

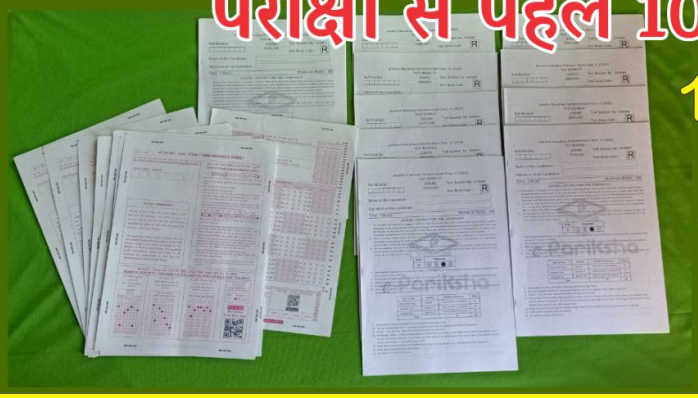

10 Model Paper
with
10 OMR Sheet

Call @ 8696503800

Section 2: Arithmetic Test

The main purpose of this test is to measure candidate's basic competencies in Arithmetic. All the Twenty questions of this test will be based on the following 15 topics

1. Number and numeric system.
2. Four fundamental operations on whole number.
3. Fractional number and four fundamental operations on them.
4. Factors and multiples including their properties.
5. LCM and HCF of numbers.
6. Decimals and fundamental operations on them.
7. Conversion of fractions to decimals and vice-versa.
8. Measurement of length, mass, capacity, time, money etc.
9. Distance, time and speed.
10. Approximation of expressions.
11. Simplification of Numerical Expressions,
12. Percentage and its applications.
13. Profit and loss.
14. Simple interest.
15. Perimeter, area and volume.

Note:- Emphasis will be more on testing of understanding and application of the concepts and skills involved. In order to provide some guidance to the candidates on the types of questions that are expected in Arithmetic Test, a few examples are given below-

Example - 1 (Test of Understanding):

What is the prime factorization of 1000?

A. **10x10x10** **C.** **2 x 2 x 2 x5 x 5**

B. **2x5x5x10** **D.** **2 x 2x 2 x 5 x5 x 5**

A factorization of a number is said to be a prime factorization if (i) the product of the factors (taking a factor as many times as it occurs) is equal to the given number, and (ii) each factor is a prime number. Here only option D satisfies both the requirements. As such, **option D is the correct answer**.

Example 2 (Test of Understanding):

What is the average of first four odd numbers?

A. 5 B. 4 C. 5 D. 16

The first four odd numbers are 1, 3, 5 and 7. Their average is (l+3+5+7)/4. As such, **option B is the correct answer**.

Example 3 (Test of Application):

A 1 km. long goods train is running at speed of 1 km per 3 minutes. The time taken by this train to pass through 2 km. long tunnel is:

A. 1 minute C. 6 minutes

B. 3 minutes D. 9 minutes

The tunnel is 2 km. long and the train is 1 km. in length. The train will have to cover a total distance of 3 km. in order to pass through the tunnel running at a speed of 1 km per 3 minutes, the train will take 9 minutes to pass through the tunnel and that is the correct answer. As such, **option D is the correct answer**.

Section 3: Language Test.

The main purpose of this test is to assess reading comprehension of the candidates. The test consists of four passages. Each passage is followed by 5 questions. Candidates shall read each passage carefully and answer the questions that follow.

Given below is a specimen passage and the questions follow the passage.

PASSAGE

Forests are useful to us in many ways. They provide us with timber to build houses and make furniture. Forests also provide us with wood for fuel and making paper. They provide shelter for birds, wild animals and insects. Forests bring rainfall. Existence of forests is very important for the preservation of the ecosystem. The fact that we have to care for an ecosystem is indisputably established. Wise use of the environment and its resources are essential for man's continued survival.

1. **To preserve the ecosystem, existence of.....is essential.**

A. forests C. animals

B. human beings

D. resources

Correct answer is A

2. Opposite of preservation' is.....

A. conservation

B. Shelter

C. construction

D.destruction

Correct answer is D

3. Which one of the following is not a synonym of 'wise'?

A. Sensible

B. Intelligent

C. Humorous

D. Judicious

Correct answer is C

4. Carpenters depend on forests because they provide.....

A. wood for fuel

B. wood for making paper

C. timber to make furniture

D. houses for animals

Correct answer is C

5. Wild animals will become homeless if.....

A. paper mills are destroyed

B. houses are built

C. forests are destroyed

D. ecosystem is taken

Correct answer is C

नमस्कार,

नवोदय विद्यार्थियों, अभिभावकों एवं कोचिंग संचालकों

जवाहर नवोदय प्रवेश परीक्षा **कक्षा – 6** की तैयारी हेतु हमारी टीम द्वारा **10 प्रैक्टिस मॉडल पेपर एवं गणित के 1200 अतिमहत्त्वपूर्ण प्रश्न (Topic Wise) हल सहित** बनाये गये है ये सभी प्रैक्टिस सेट्स **हिन्दी माध्यम (Hindi Medium)** और **अंग्रेजी माध्यम (English Medium)** में तैयार किये गये है

प्रैक्टिस मॉडल पेपर सेट – 1 (हिन्दी व अंग्रेजी माध्यम) की **Sample PDF** हमारी वेबसाइट **www.navodayaschool.in** से डाउनलोड कर सकते हो

अगर आपको प्रैक्टिस मॉडल पेपर सेट - 1 से सेट -10 तक के पेपर (हिन्दी व अंग्रेजी माध्यम) प्रिंटेड (हार्ड कॉपी) में चाहिए हो हमारी **हेल्पलाइन नंबर 8696 50 3800** पर कॉल करके पूरी जानकारी ले सकते हो

नोट:- प्रिंटेड हार्ड कॉपी आपके पते (Address) पर डाक द्वारा स्पीड पोस्ट के माध्यम से भेजी जाएगी

ध्यान दें :- सभी प्रैक्टिस मॉडल पेपर के साथ **Original OMR (FREE)** दी जाएगी (ऑफर सीमित समय के लिए)

विशेष:-

1. स्कूल एवं कोचिंग सेंटर अगर सभी मॉडल पेपर Collaboration में अपना नाम एवं वाटरमार्क के साथ भी ले सकते है
2. ये सभी मॉडल पेपर हमारी टीम द्वारा पुरे भारत में भेजे जाते है
3. ये सभी मॉडल पेपर नवोदय विद्यालय की तैयारी करवाने वाले अनुभवी अध्यापकों द्वारा तैयार किये गये है
3. हमारी टीम द्वारा बनाये गये गणित के 1200 अतिमहत्त्वपूर्ण प्रश्न (Topic Wise) हल सहित प्रश्न सेट विगत वर्षों में नवोदय में चयन के लिए रामबाण साबित हुए है

अधिक जानकारी के लिए हमारी वेबसाइट www.navodayaschool.in पर विजिट कीजिये या 8696 50 3800 पर कॉल कीजिये

Join Navodaya Vidyalaya Whatsapp Group

Join Whats APP Group

Click Here for Join

Join Navodaya Vidyalaya Telegram Channel

Join Telegram Channel

Click Here for Join

Join Navodaya Vidyalaya Website

Go To Website

Click Here for Go to Website

Join Navodaya Vidyalaya Youtube Channel

ePariksha Navodaya Classes

SUBSCRIBE

Click Here

Download ePariksha APP

Download ePariksha APP

Click Here for Join

नवोदय परीक्षा के लिए Maths (गणित) की 2000 Questions वाली रामबाण पुस्तक

आपकी तैयारी को बेहतर करके नवोदय विद्यालय में Selection दिलाने वाली Maths (गणित) की 2000 Questions वाली पुस्तक जो आपके नवोदय प्रवेश परीक्षा कक्षा – 6 में रामबाण साबित होने वाली है. आज ही Order कीजिये नवोदय परीक्षा के लिए Maths (गणित) की रामबाण पुस्तक.

Navodaya Class 6 Maths Book Order करने के लिए अभी Call या Whatsapp करें – 8696503800 (ePariksha India)

Join Whats APP Group
Click Here for Join

Download ePariksha APP
Click Here for Join

Join Telegram Channel
Click Here for Join

Go To Website
Click Here for Go to Website

Join Facebook Page
Click Here for Join

ePariksha Navodaya Classes
SUBSCRIBE
Click Here

हमारे Social Media से जुड़ने के लिए ऊपर दिए गये Link पर Click करें. (For Join with us at Social Media click above links.)

Welcome to navodayaschool.in , यहाँ आपको Navodaya Entrance Exam से सम्बंधित सभी News, Study Notes, Daily Practice Quiz, Free Practice PDF मिलेगी.

Navodaya & School Entrance Exam से सम्बंधित Latest News, Practice Papers, Daily Free Quiz, Previous Papers PDF प्राप्त करने के लिए 8696503800 पर WhatsAPP Message कीजिये.

" NavodayaSchool.in "

For Daily Updates & Free PDF Notes & EBook Join Us –

Important Links -	
WhatsAPP Group	https://bit.ly/NavodayaStudyGroup
Telegram Channel	http://bit.ly/NavodayaTelegramChannel
Navodaya School Website	https://navodayaschool.in/
ePariksha Navodaya APP	https://bit.ly/eParikshaAPP
Navdaya School Youtube Channel	https://bit.ly/eParikshaNavodayaYoutubeChannel
Navodaya School Study telegram Group	http://bit.ly/NavodayaTelegramGroup

Thank You for studying with us……. Keep learning

---------- Must Join This Community ----------

Navodaya Preparation Student Community –

http://bit.ly/NavodayaTelegramGroup